Cambridge Assessment International Education

Cambridge O Level

COMMERCE **7100/12**

Paper 1 Multiple Choice **October/November 2021**

1 hour

You must answer on the multiple choice answer sheet.

You will need: Multiple choice answer sheet
Soft clean eraser
Soft pencil (type B or HB is recommended)

INSTRUCTIONS

- There are **forty** questions on this paper. Answer **all** questions.
- For each question there are four possible answers **A**, **B**, **C** and **D**. Choose the **one** you consider correct and record your choice in soft pencil on the multiple choice answer sheet.
- Follow the instructions on the multiple choice answer sheet.
- Write in soft pencil.
- Write your name, centre number and candidate number on the multiple choice answer sheet in the spaces provided unless this has been done for you.
- Do **not** use correction fluid.
- Do **not** write on any bar codes.
- You may use a calculator.

INFORMATION

- The total mark for this paper is 40.
- Each correct answer will score one mark.
- Any rough working should be done on this question paper.

This document has **12** pages. Any blank pages are indicated.

IB21 11_7100_12/2RP
© UCLES 2021

https://xtremepape.rs/

1 Which activity is part of primary production?

A canning fish

B constructing roads

C growing crops

D making bicycles

2 Which list contains only direct services?

A accounting, nursing, teaching

B advertising, insurance, shopkeeping

C bottling, car manufacturing, road building

D farming, mining, quarrying

3 What does division of labour mean?

A Men and women do different tasks.

B Older workers are more skilful than younger workers.

C Production is divided into separate tasks.

D Workers can only work at certain times.

4 Commerce helps production by

A changing raw materials into finished goods.

B enabling goods to be distributed.

C providing necessary raw materials.

D using machines to produce a variety of goods.

© UCLES 2021

https://xtremepape.rs/

5

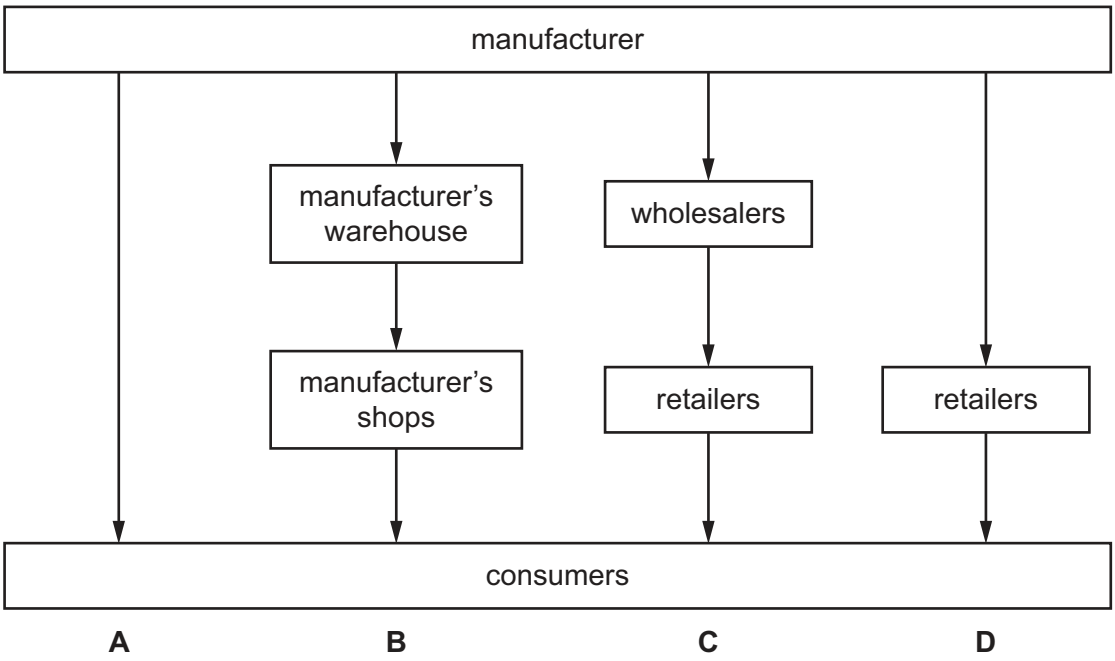

The diagram shows four channels of distribution.

Which channel is direct selling?

6 How do bar codes assist retailers?

A by advertising goods and services to consumers

B by giving after-sales service

C by producing helpful information to consumers

D by providing information on stock levels

7

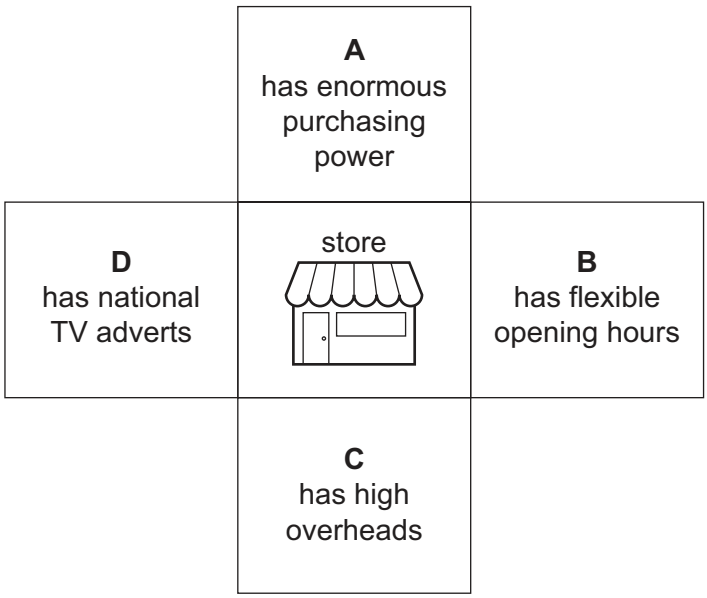

What is a characteristic of a small-scale retailer?

https://xtremepape.rs/

8 What is meant by mobile shopping?

A collecting pre-ordered goods from a shopping centre

B having demonstrations at home by salespeople

C using smartphones or tablets to buy goods

D visiting several shops to examine products

9 Why do many retailers offer credit to their customers?

A Customers can improve their standard of living.

B It will reduce their overheads.

C Their competitors already offer credit.

D They have to wait for payments.

10 Mrs Wang's computer needs urgent repairs. She has no money until she receives her salary next month.

What is the **best** way to pay for these repairs?

A bank loan

B credit card

C debenture

D debit card

11 A wholesaler benefits manufacturers by

A giving information on record keeping.

B informing them of market trends.

C operating a cash and carry warehouse.

D providing a wide range of goods.

https://xtremepape.rs/

12 The business cards shown are used by four intermediaries.

Which intermediary does **not** have possession of goods?

A

AA Brokers
Adelaide
Australia

B

BB Export merchants
Lahore
Pakistan

C

CC Factors
London
United Kingdom

D

DD Wholesalers
Mumbai
India

13 The diagram shows part of an invoice paid by a retailer.

20 cases	canned pineapple @ $10 per case	$200
	less 20% trade discount	$40
	Total	$160

If two damaged cases of pineapple are returned, what should the supplier send to the retailer?

A a credit note for $20

B a credit note for $16

C an invoice for $144

D a receipt for $16

14 Trade discount is offered by wholesalers to

A encourage buyers to place large orders.

B persuade retailers to make prompt payment.

C reduce delivery charges.

D sell goods at higher prices.

https://xtremepape.rs/

15 TT Telephone Company gives its customers 10% discount for bills paid within 10 days.

Mrs Patel received this bill.

TT Telephone Company

Date: 1 November

Line rental	$130.00
Cost of calls	$50.00
Total	$180.00

Terms: 10% 10 days.

How much will Mrs Patel pay if she pays on 5 November?

A $80 **B** $162 **C** $180 **D** $198

16 The table shows a country's international trade.

	$bn
visible imports	50
visible exports	60
invisible imports	28
invisible exports	46

What is the balance on the current account of the Balance of Payments?

A –$36 bn **B** –$28 bn **C** $28 bn **D** $36 bn

17 What is **not** a function of a customs authority?

A checking non-dutiable goods arriving at freeports

B collecting statistics of imports and exports

C ensuring any import quotas are not exceeded

D owning bonded warehouses at docks and airports

18 Which difficulty is **not** experienced when trading abroad?

A different legal systems

B distance

C language barriers

D payments of excise duties

https://xtremepape.rs/

19 Which statement about advertising is correct?

A Advertising expenditure is always passed on to the consumer.

B Advertising is a waste of money as it does not benefit the manufacturer or the retailer.

C Advertising needs to be regulated, otherwise it may have a harmful impact on society.

D Advertising should be ignored as it is not honest or truthful.

20 Why would a tractor manufacturer advertise in a trade journal?

A captive audience

B cheap advertising space

C national coverage

D targeted market

21 An international perfume business pays a famous pop singer to advertise its latest fragrance.

Which method of appeal is being used?

A health

B hero worship

C humour

D hygiene

22 Amos wants to use the internet to promote his business. He places a pop-up advert on the website of a well-known company.

What advantage is gained by Amos?

A endorsement by the well-known company

B mailing list of many potential customers

C professional design of the advertisement

D regular and frequent worldwide publicity

23 Why is communication important in the global economy?

A to enable companies to contact customers worldwide

B to move goods urgently required

C to promote goods nationwide

D to transport people over long distances

https://xtremepape.rs/

24 Which Post Office service should be used to send valuables?

A cash on delivery

B express delivery

C letter post

D registered post

25 What is the **best** way to transport 20 kg of gold jewellery from a jeweller in Hong Kong to a jeweller in London?

A by air, sea and road

B by road, air and rail

C by road, air and road

D by road, air and sea

26 Which product would a container ship be used to transport?

A furniture

B live animals

C newspapers

D urgent medical supplies

27 How may some goods ordered on the internet be delivered to customers' homes?

A drones

B hovercraft

C ferry

D railway

28 The owner of an apple farm requires a warehouse because apples are

A durable.

B expensive.

C mass produced.

D seasonal.

https://xtremepape.rs/

29 What is the basis of insurance?

A indemnity

B insurable interest

C pooling of risk

D subrogation

30 Which risk would be covered by employer's liability insurance?

A worker crashes car on way to work

B worker injured falling on wet factory floor

C workers' canteen closed due to hygiene concerns

D workers' wages reduced due to downturn in economy

31 Solomon has information from four insurance companies, **A**–**D**. He wants to insure two shops he owns. One shop is in Area 1 and one shop is in Area 2.

Which insurance company offers the cheapest premium to insure both shops?

	Area 1	Area 2
A	$400	$500
B	$500	$500
C	$300	$500
D	$600	$700

32 Banks give customers a PIN to

A allow facial recognition by counter staff.

B enable easy access to overdraft facilities.

C encourage movement towards a cashless society.

D provide secure access when using an ATM.

33 What is a mobile wallet?

A documentary letter of credit

B foreign currency exchange

C night safe service

D payment app on a smartphone

https://xtremepape.rs/

34 Who owns a public sector enterprise?

A private individuals

B shareholders

C the management

D the state

35 A multinational is a company that

A has factories in one country.

B imports goods from other countries.

C produces in many countries.

D sells goods in one country.

36 The table shows a firm's financial data.

	$
cost of sales	600 000
gross profit	200 000
purchases	300 000
total expenses	100 000

What is the profit for the year?

A $100 000 **B** $300 000 **C** $400 000 **D** $500 000

37 Mr Ahmed owns a small, loss-making retail store. He wants to make a profit.

What is the **most** suitable method of achieving this?

A distributing promotion leaflets locally

B installing extra security measures

C making a large car park for customers

D refitting the whole store

38 What is a political factor which affects the commercial activity in a country?

A a general election which changes the government

B a greater number of young people in the country

C a rise in the number of people unemployed

D an increase in the use of wind and solar energy

https://xtremepape.rs/

39

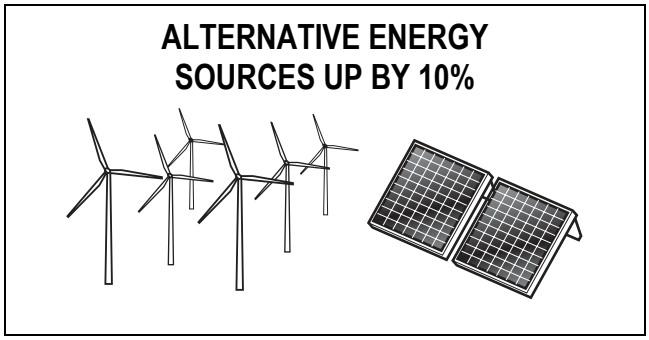

This headline appeared in a newspaper.

What is the purpose of alternative energy sources?

A to reduce global warming

B to reduce hazardous products

C to reduce noise pollution

D to reduce traffic congestion

40 Javed bought a TV which became faulty after 10 days. He was refused a replacement or a refund.

Which consumer right has been broken?

A choice

B information

C redress

D service

https://xtremepape.rs/

BLANK PAGE

Permission to reproduce items where third-party owned material protected by copyright is included has been sought and cleared where possible. Every reasonable effort has been made by the publisher (UCLES) to trace copyright holders, but if any items requiring clearance have unwittingly been included, the publisher will be pleased to make amends at the earliest possible opportunity.

To avoid the issue of disclosure of answer-related information to candidates, all copyright acknowledgements are reproduced online in the Cambridge Assessment International Education Copyright Acknowledgements Booklet. This is produced for each series of examinations and is freely available to download at www.cambridgeinternational.org after the live examination series.

Cambridge Assessment International Education is part of the Cambridge Assessment Group. Cambridge Assessment is the brand name of the University of Cambridge Local Examinations Syndicate (UCLES), which itself is a department of the University of Cambridge.

© UCLES 2021

https://xtremepape.rs/